Ten-Frame Number Representation and Formation 11 to 20 Activity

Practise forming the numerals 11 to 20. Then, find the ten-frame picture which represents the number and match it to the numeral.

11	12	13	14	15

16	17	18	19	20

twinkl

visit twinkl.com

twinkl Quality Standard Approved

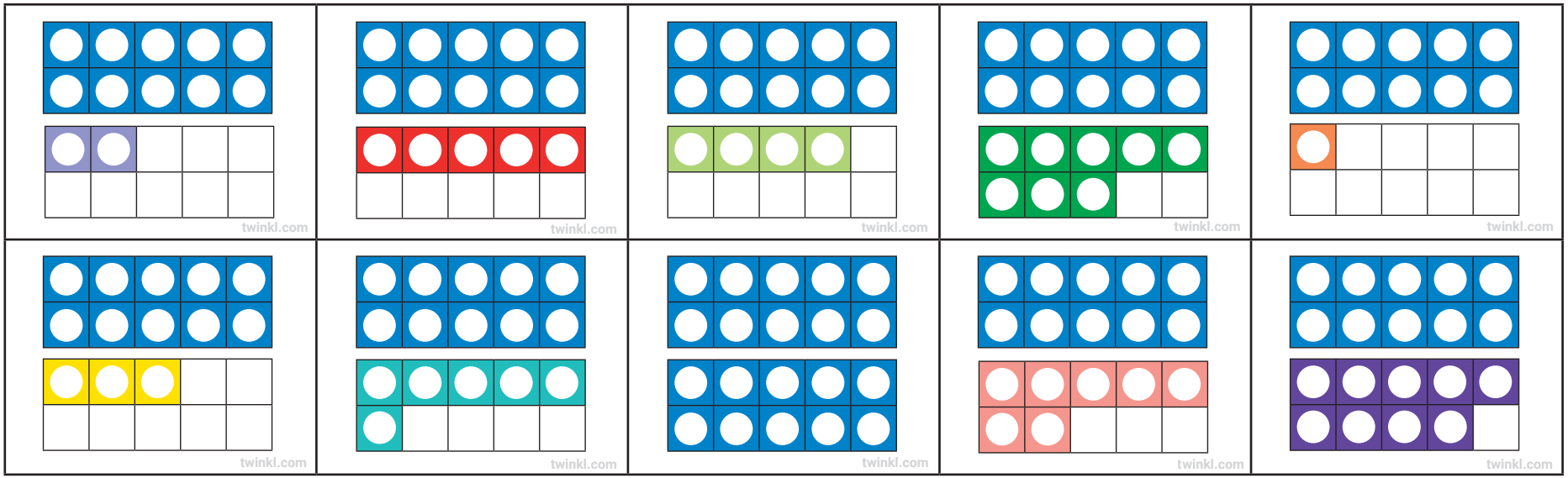
twinkl.com
twinkl.com
twinkl.com
twinkl.com
twinkl.com
twinkl.com
twinkl.com
twinkl.com
twinkl.com
twinkl.com